ENCLAVES & EXCLAVES

A TOUR OF THE WORLD'S GEOGRAPHICALLY ENGULFED AND ORPHANED PLACES

Directions: Follow the link to the online ESRI storymap about enclaves and exclaves. As you scroll through the storymap, answer the questions on the worksheet.

http://storymaps.esri.com/stories/2017/enclaves-exclaves/index.html

Define ENCLAVE	Define EXCLAVE

Identify the territories in the above illustration that are ENCLAVES?

-
-
-

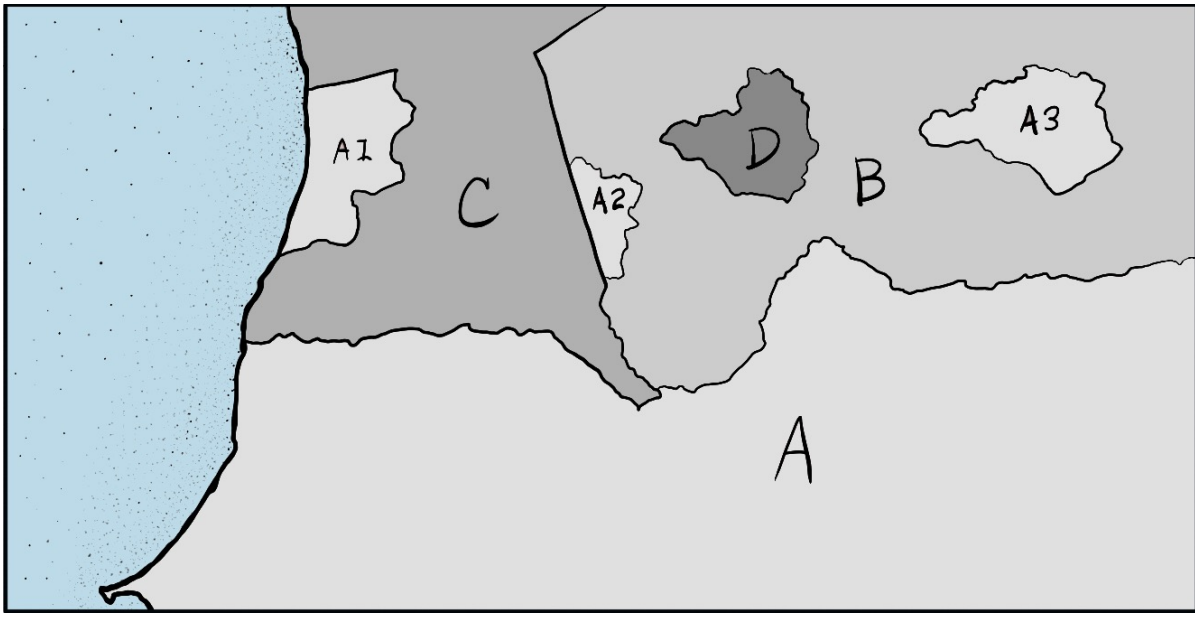

Identify the territories in the illustration at right that are EXCLAVES?

-
-

Name the two ENCLAVES within Italy.

-
-

Discuss the main reason that Italy's ENCLAVES were created?

-

Explain why Lesotho was created as an ENCLAVE within South Africa.

-

Describe why Andorra is not considered an ENCLAVE?

-

Name a Spanish EXCLAVE that lies within the territory of France.

-

Name the EXCLAVE of Azerbaijan.

-

  Discuss why this EXCLAVE played a prominent role circa 1990.

-

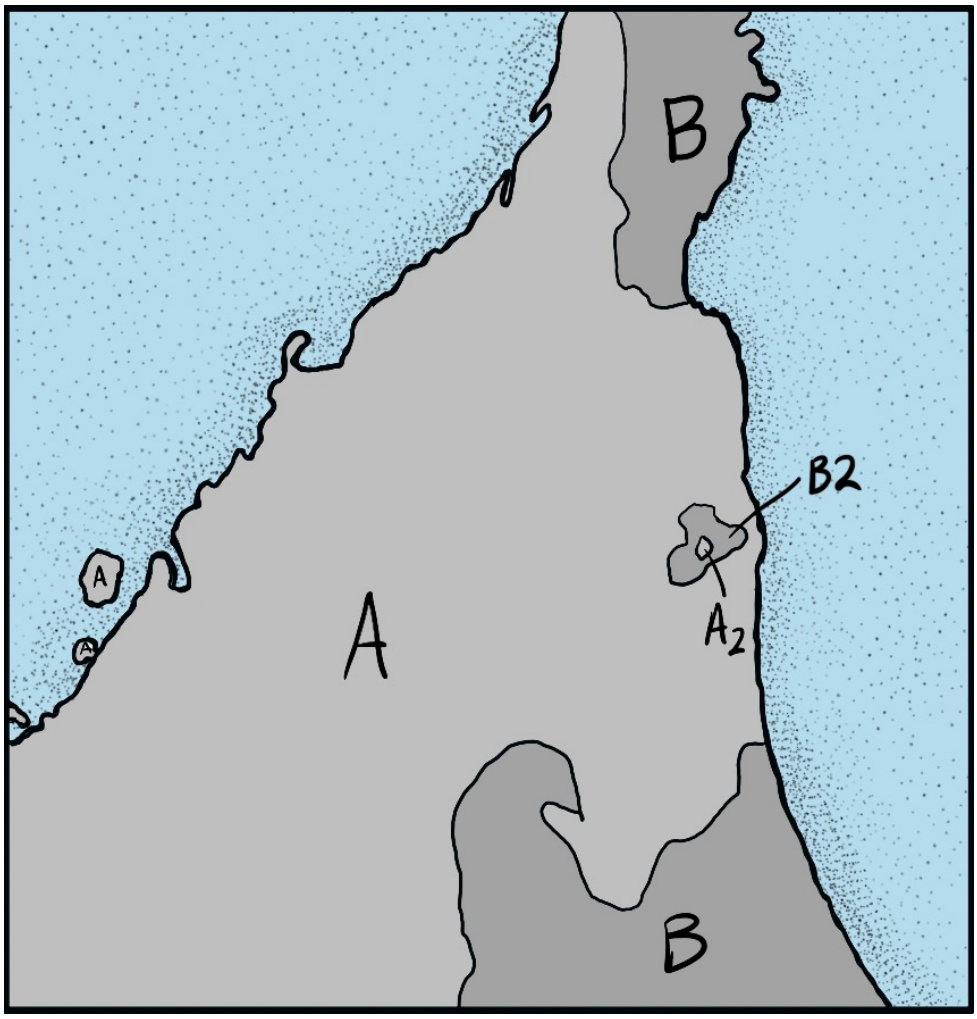

Identify proper names for the EXCLAVES in the illustration at left.

-
-

Identify proper names for the ENCLAVES in the illustration at left.

-
-

Identify the proper name for the second-order ENCLAVE in the illustration at right.

-